Thames View Infants

Key Stage One

Name_____

Year One Maths Homework

This homework relates to Maths work covered in class this week.

Look at the 3D shapes and write down their names. The first one is done.

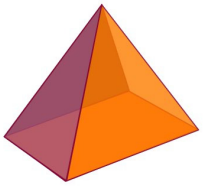	Pyramid
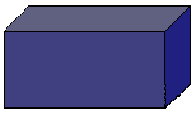	
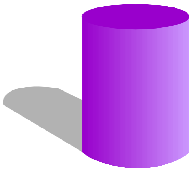	
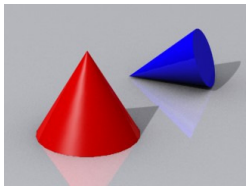	
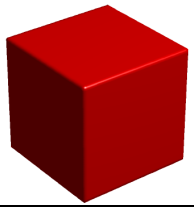	

Unless otherwise stated, we expect your child to complete these tasks independently. Please see your child's class teacher if you have any further questions on this particular piece of homework or to find out how to provide additional support/extension work.

This homework is due back to school on Friday.

Parent's Signature:_____