Thames View Infants

Year One Maths Homework

Shape	How many corners?	How many sides?
Pentagon 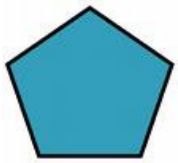		
Triangle 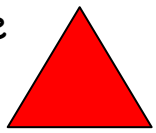		
Rectangle 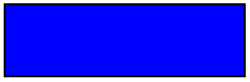		
Hexagon 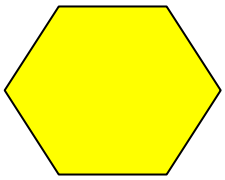		
Circle 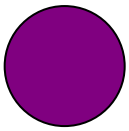		
Square 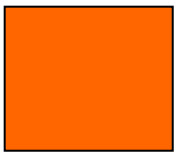		

Please return this homework by Friday.

Parents Signature_____

Date_____