1.

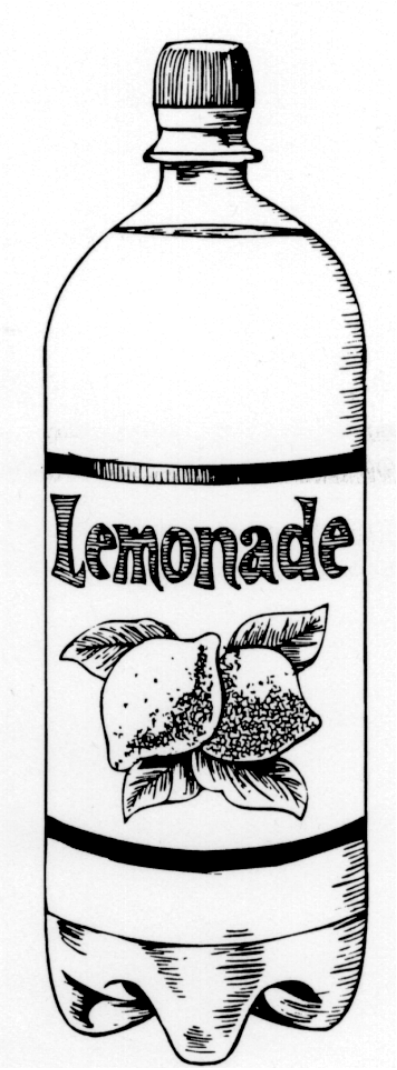

How much does the bottle hold?

Match the correct label to the bottle.

2 centimetres

2 kilograms

2 litres

2 metres

2 grams

2.

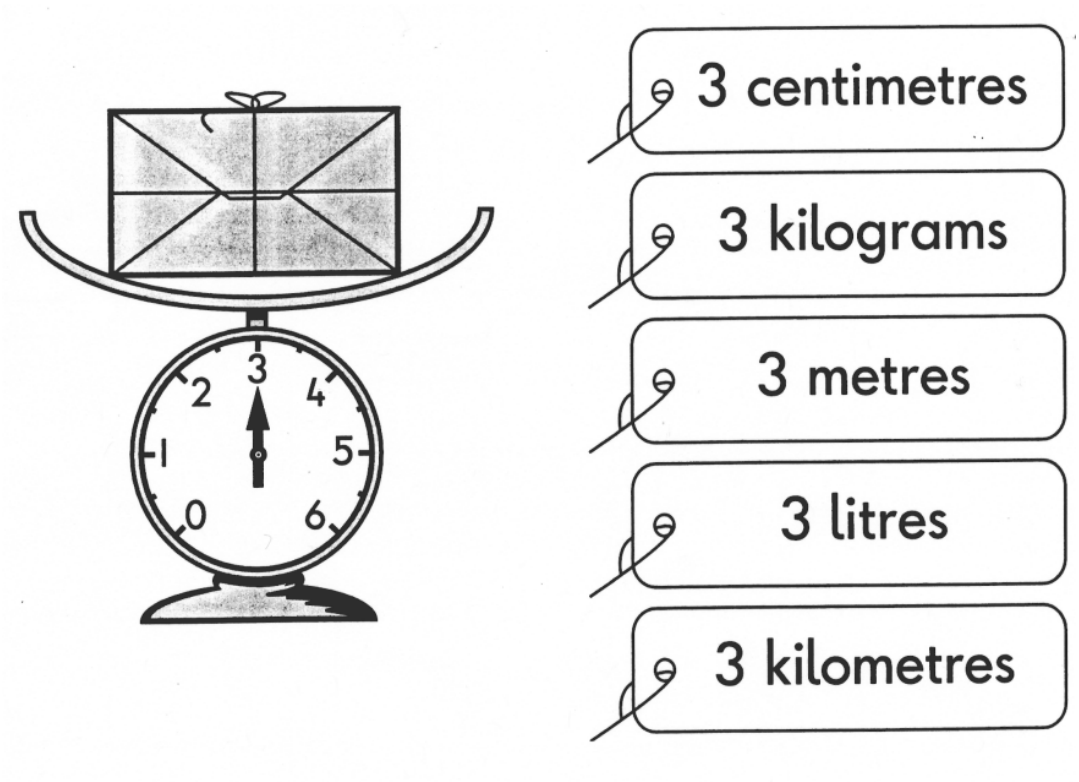

How much does this parcel weigh?

Match the correct label to the parcel.

Choose a word from the box
to finish each sentence.

kilograms
litres
metres
hours

3a.

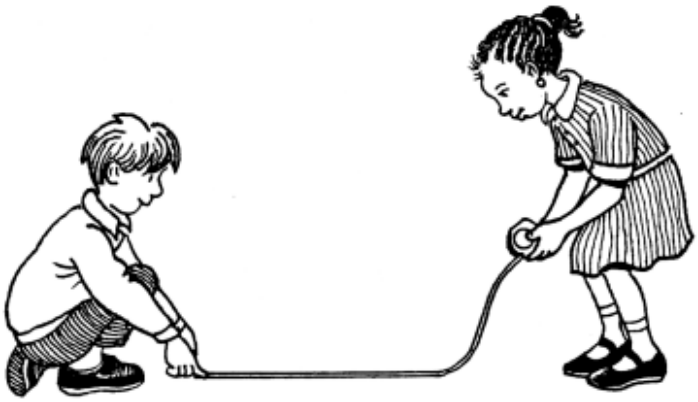

I can measure the length of the classroom

in _____ .

3b.

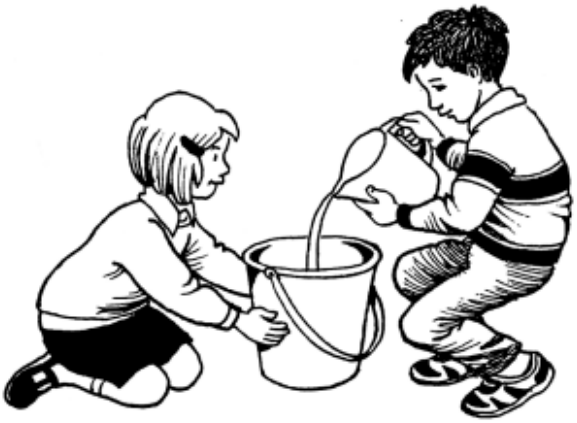

I can measure the capacity of the bucket

in _____ .

4.

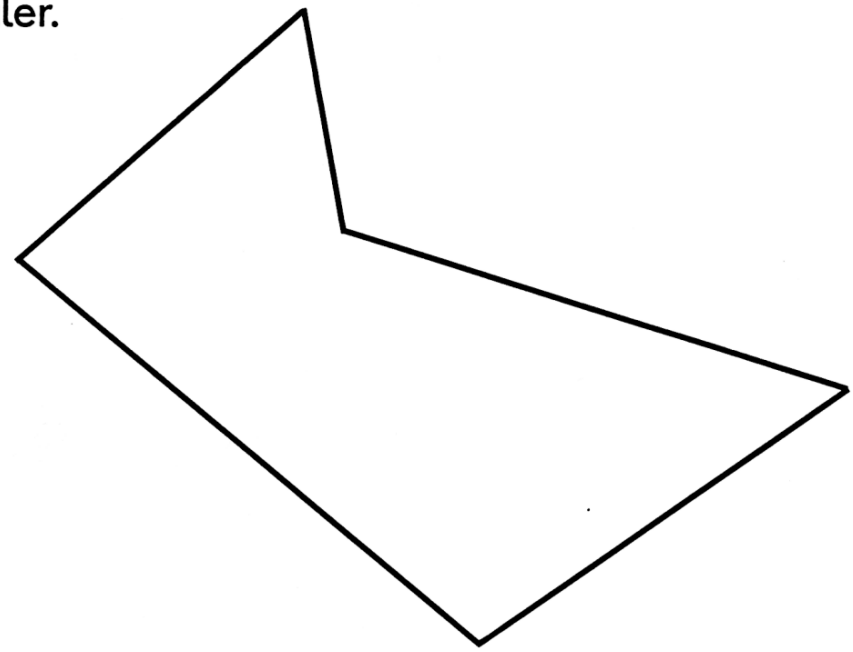

Tick (✓) the side of the shape which is **7cm** (centimetres) long.

Use a ruler.

5.

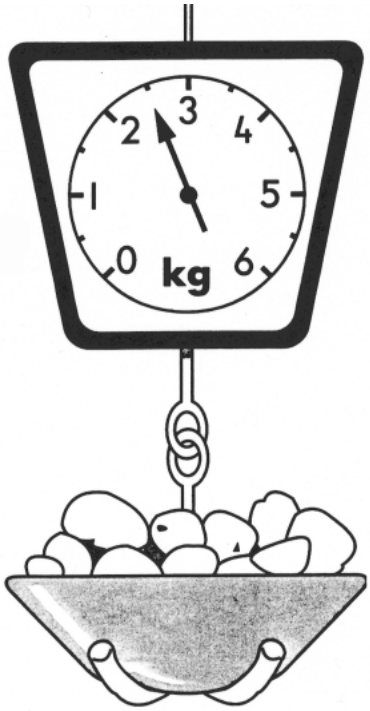

How much do the potatoes weigh?

kg

---

6. How long is a line 3 cm longer than this line?

Use a rule.

cm

7.

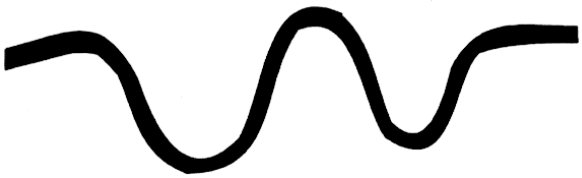

Put a ring around how long you think this line is.

5cm 16cm

8cm

12cm 20cm

---

8. Draw one line which is **twice as long** as this line.

Use a ruler.

9.

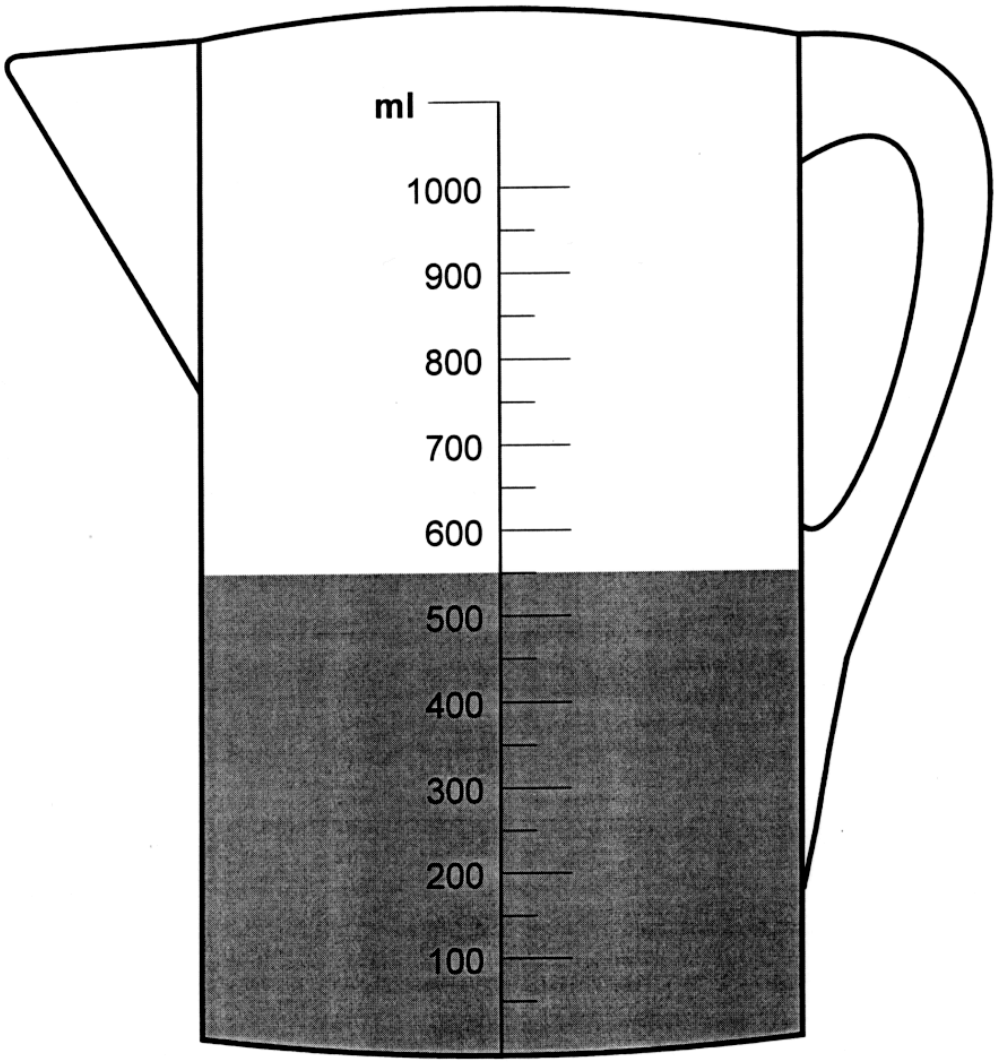

How many millilitres (ml) of water are in the jug?

millilitres

10.

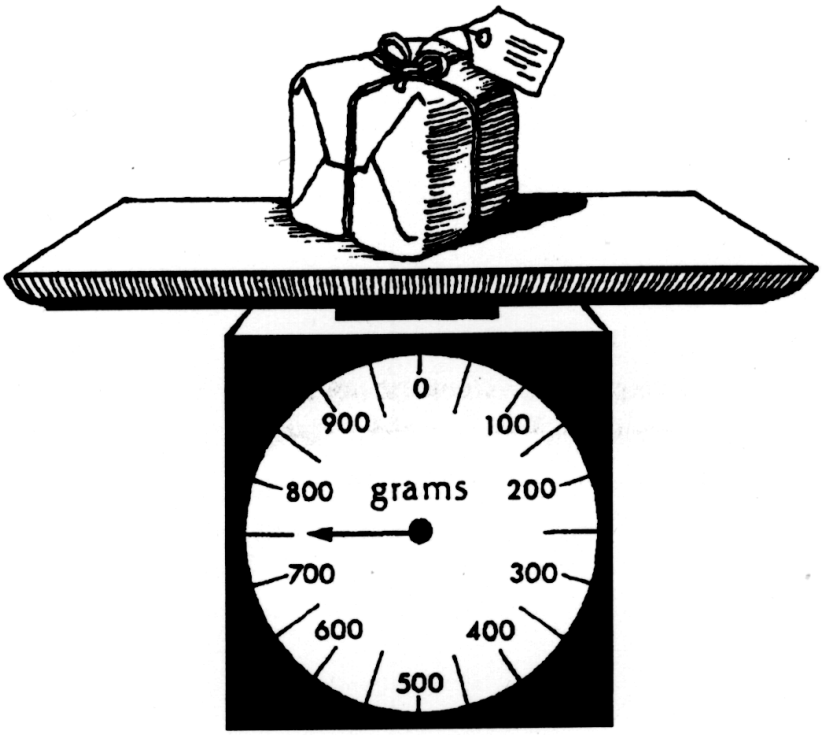

How heavy is the parcel?

grams

---

11. One side of a square is **5cm** long.

What is the total length around **all** its sides?

cm