Thames View Infant School
Key Stage One – Year 1

Name_____

Year One Maths Homework

This homework relates to Maths work covered in class this week.

Can you draw how many 1p coins needed to buy these toys.

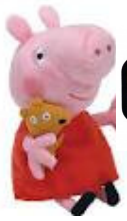 10p	
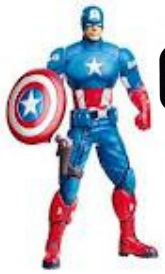 7p	
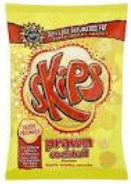 3p	
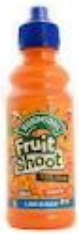 5p	
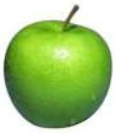 2p	

Unless otherwise stated, we expect your child to complete these tasks independently. Please see your child's class teacher if you have any further questions on this particular piece of homework or to find out how to provide additional support/extension work.

This homework is due back to school on Friday.

Parent's Signature:_____