Thames View Infant School

Key Stage One – Year 1

Name_____

Year One Maths Homework

This homework relates to Maths work covered in class this week.

- Children are using 1p's to make amounts
- Ask a grown up for some 1p's.
- How many 1p's would you need to buy these things?
- Draw the 1p's that you would need.

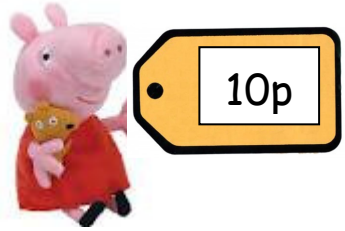	
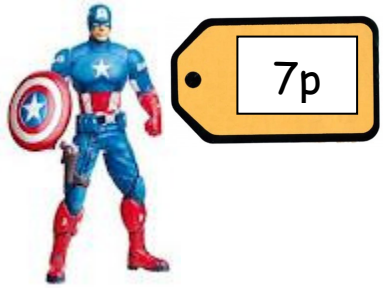	
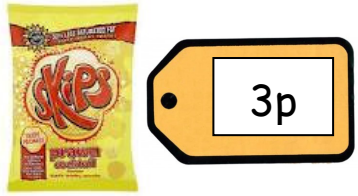	
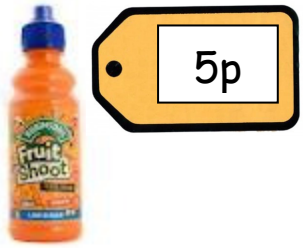	
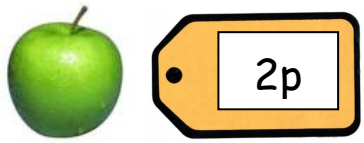	

Unless otherwise stated, we expect your child to complete these tasks independently. Please see your child's class teacher if you haveany further questions on this particular piece of homework or to find out how to provide additional support/extension work.

This homework is due back to school on Friday.

Parent's Signature:_____